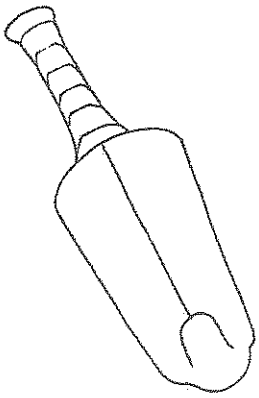

I can see a _ _ _.

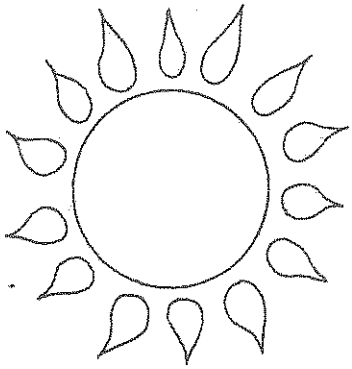

I can see the _ _ _.

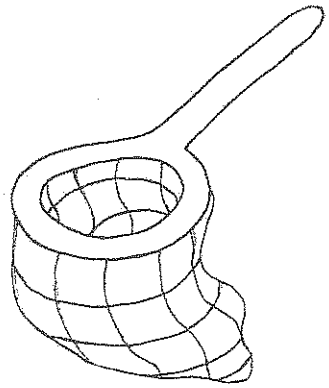

I can see a _ _ _.

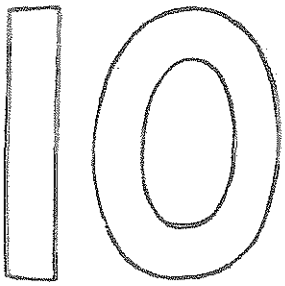

I can see a _ _ _.

Name: _____ Adding

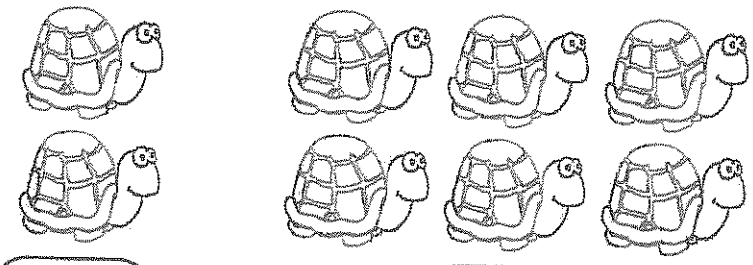

Count each set.
Add them up.
Write the total.

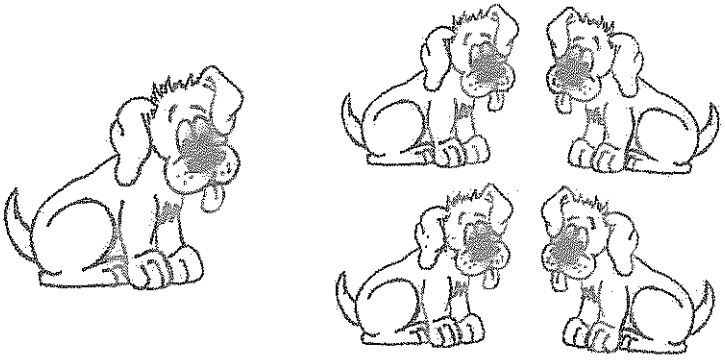

add

total

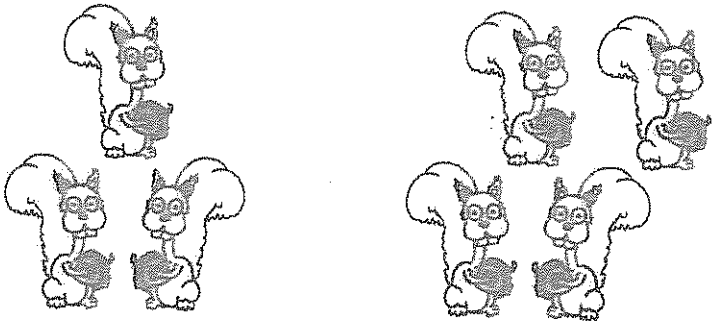

add

total

add

total

www.keynoteseducation.com © 2009 Keynotes Education Crossgate Cornwall PL15 9BX
This sheet may be printed from a personal computer and/or photocopied for educational use within the purchasing establishment